Mermaid Adventure Pack!

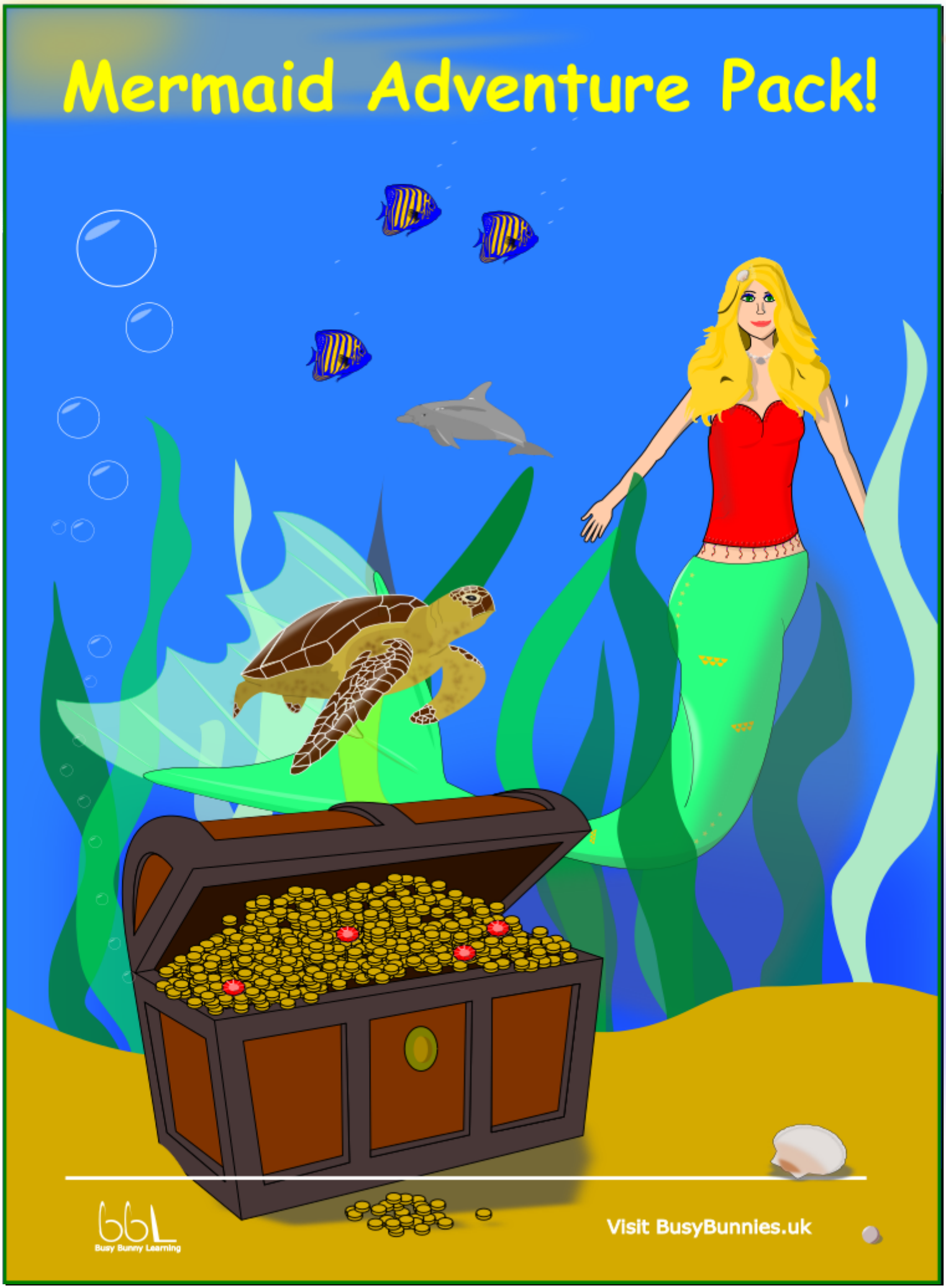

Busy Bunny Learning

Visit BusyBunnies.uk

Additiona Sheet

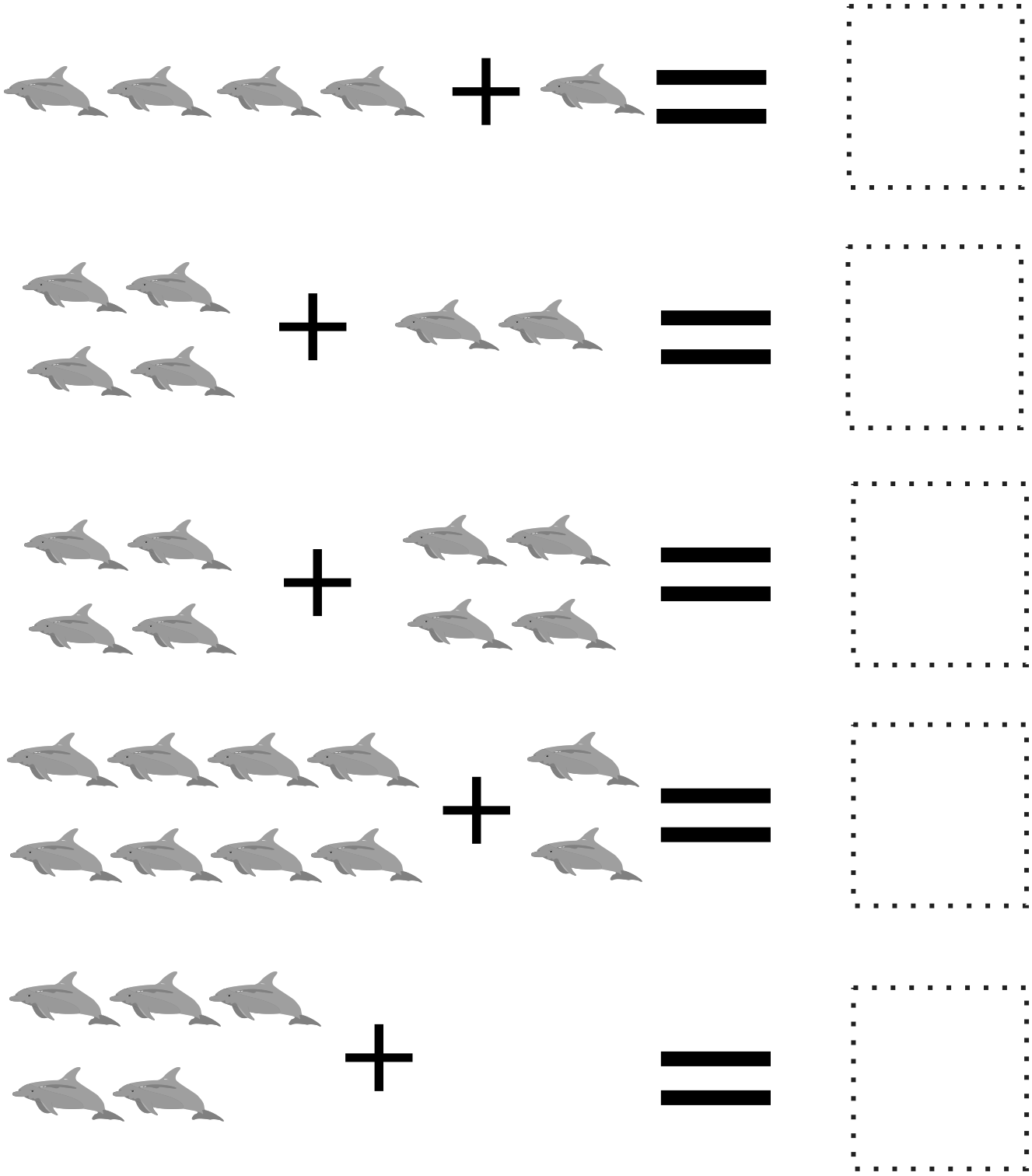

Add each line and put the total in the box

Busy Bunny Learning

Visit BusyBunnies.uk

Count to 10 Sheet

Count how many of each object you can see and put the total in the box

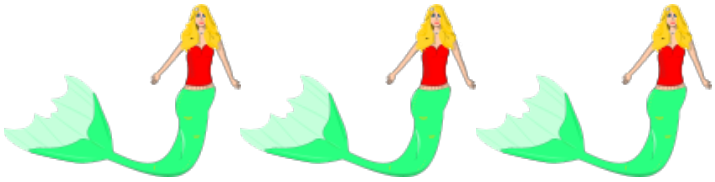

=

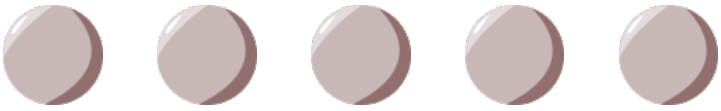

=

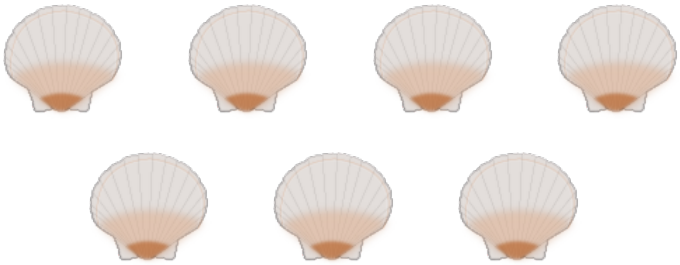

=

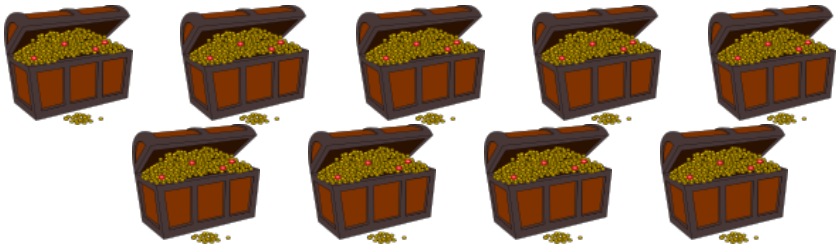

=

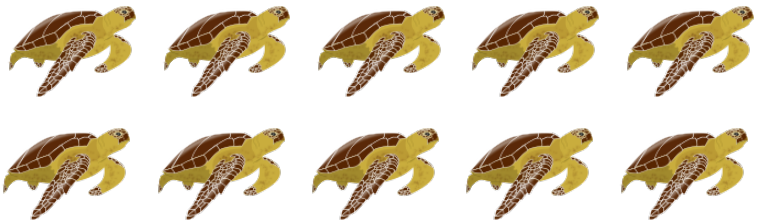

=

Sentence Starter Sheet

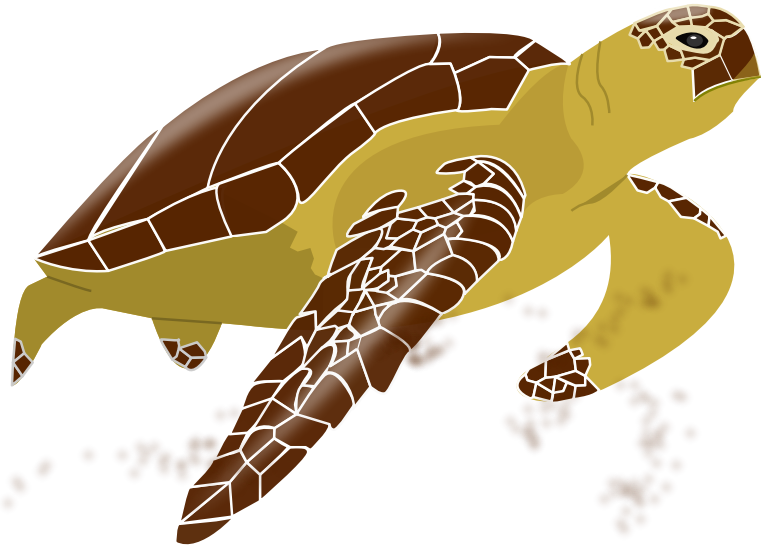

Finish each of these sentences

The sea turtle has ...

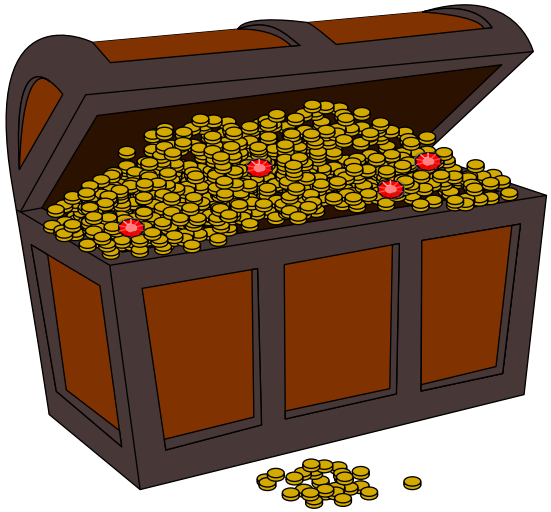

This chest is ...

Busy Bunny Learning

Visit BusyBunnies.uk

Sentence Starter Sheet

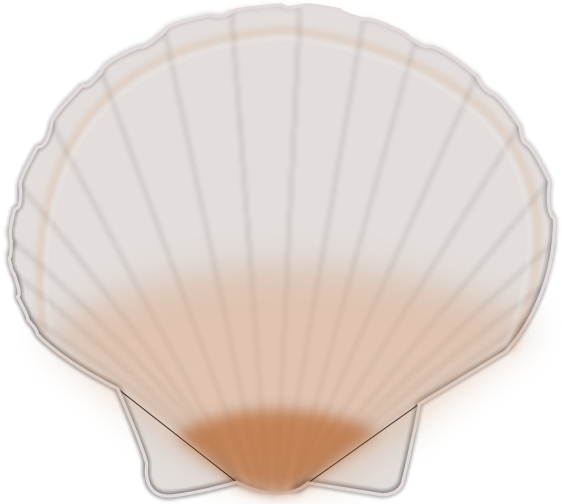

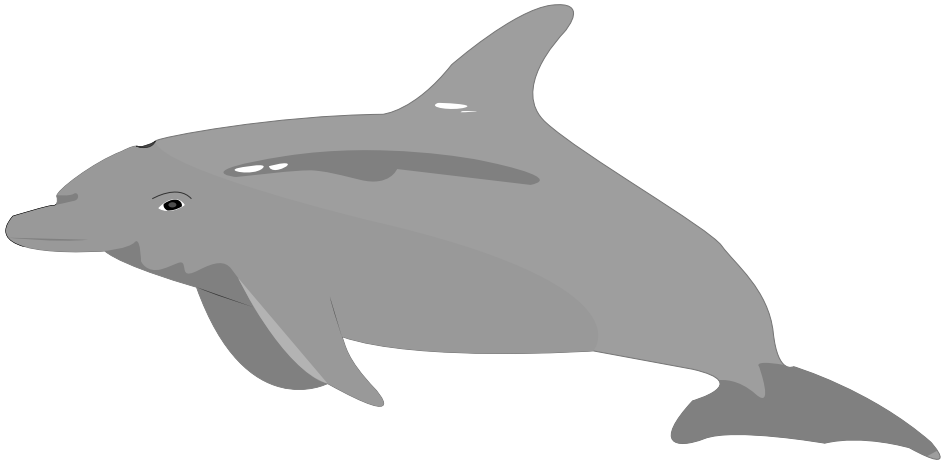

Finish each of these sentences

Shells can have ...

A dolphin can ...

Busy Bunny Learning

Visit BusyBunnies.uk

Draw Yourself ...as a mermaid

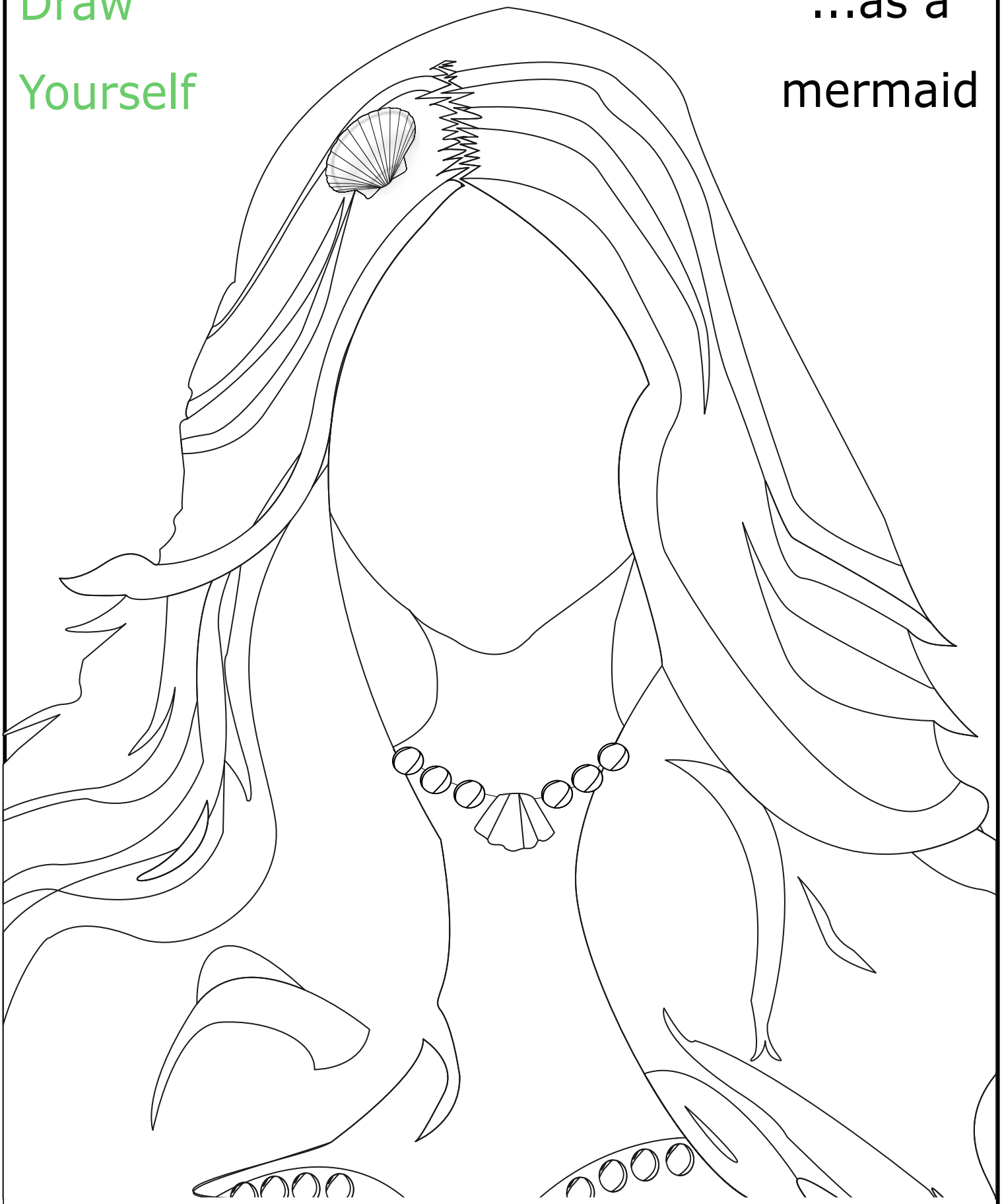

Busy Bunny Learning

Visit BusyBunnies.uk

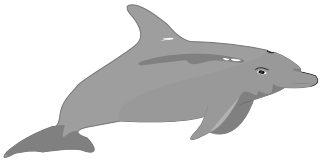

Treasure Map Maze

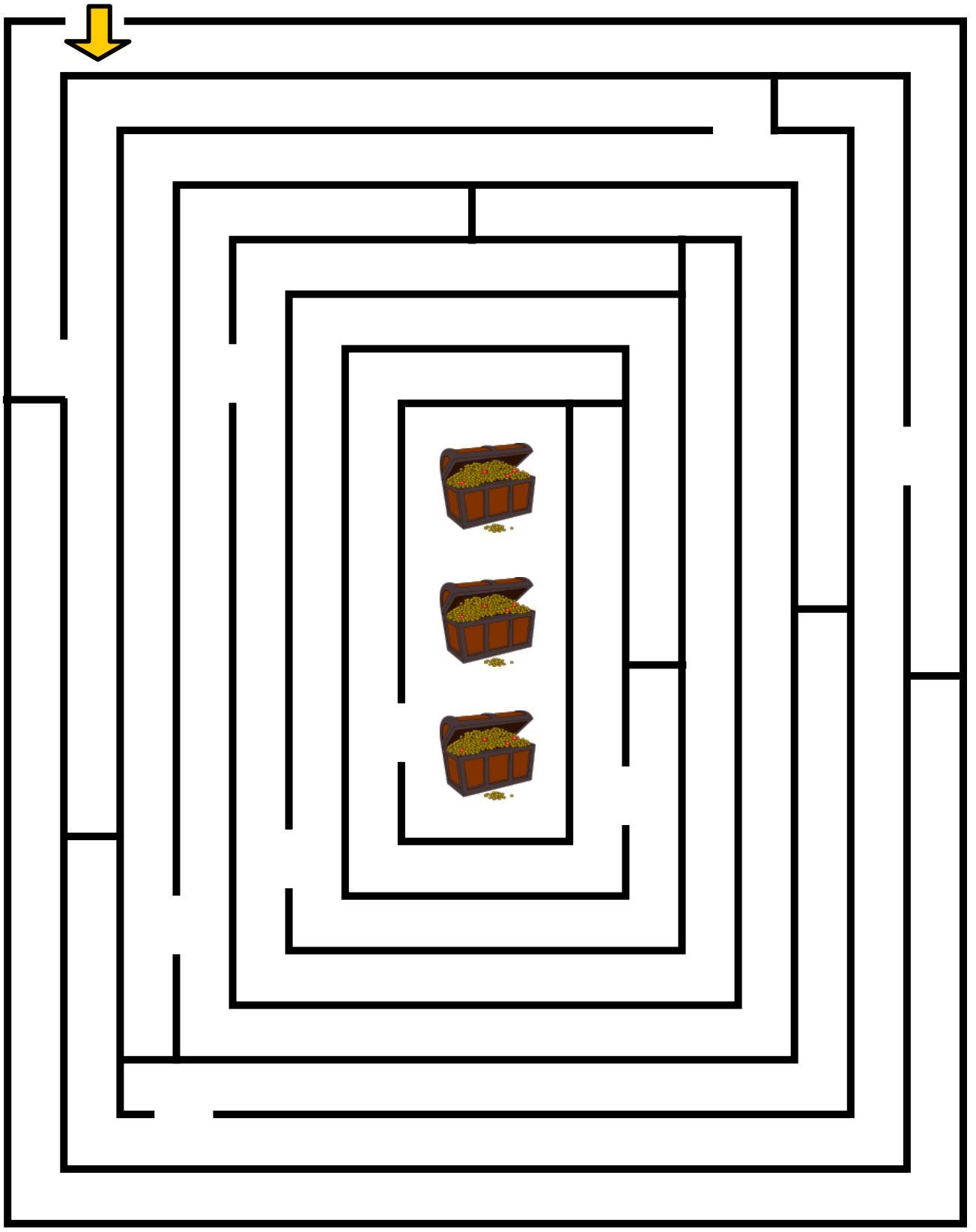

Help dolphin find his treasure!

Start Here

Busy Bunny Learning

Visit BusyBunnies.uk

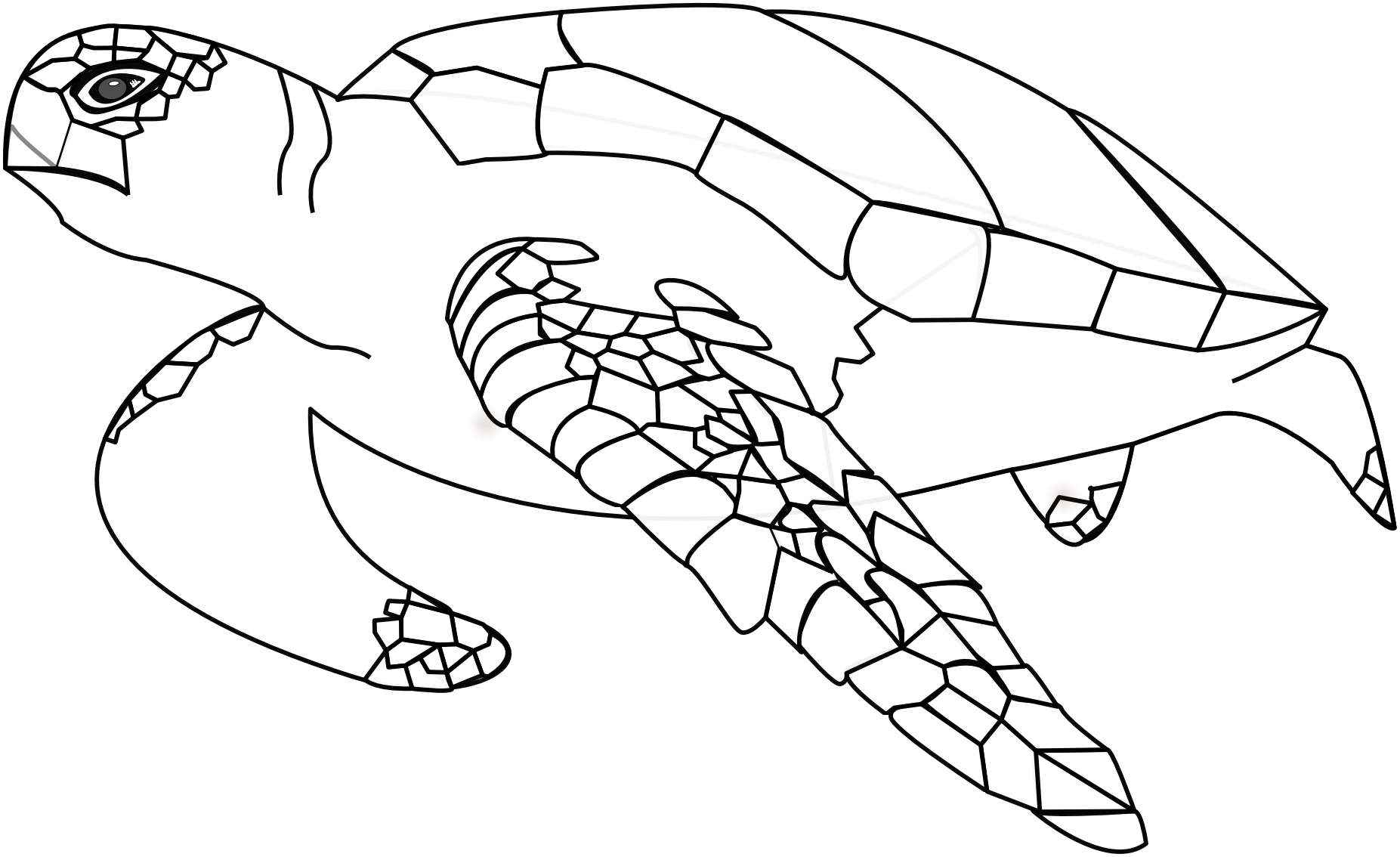

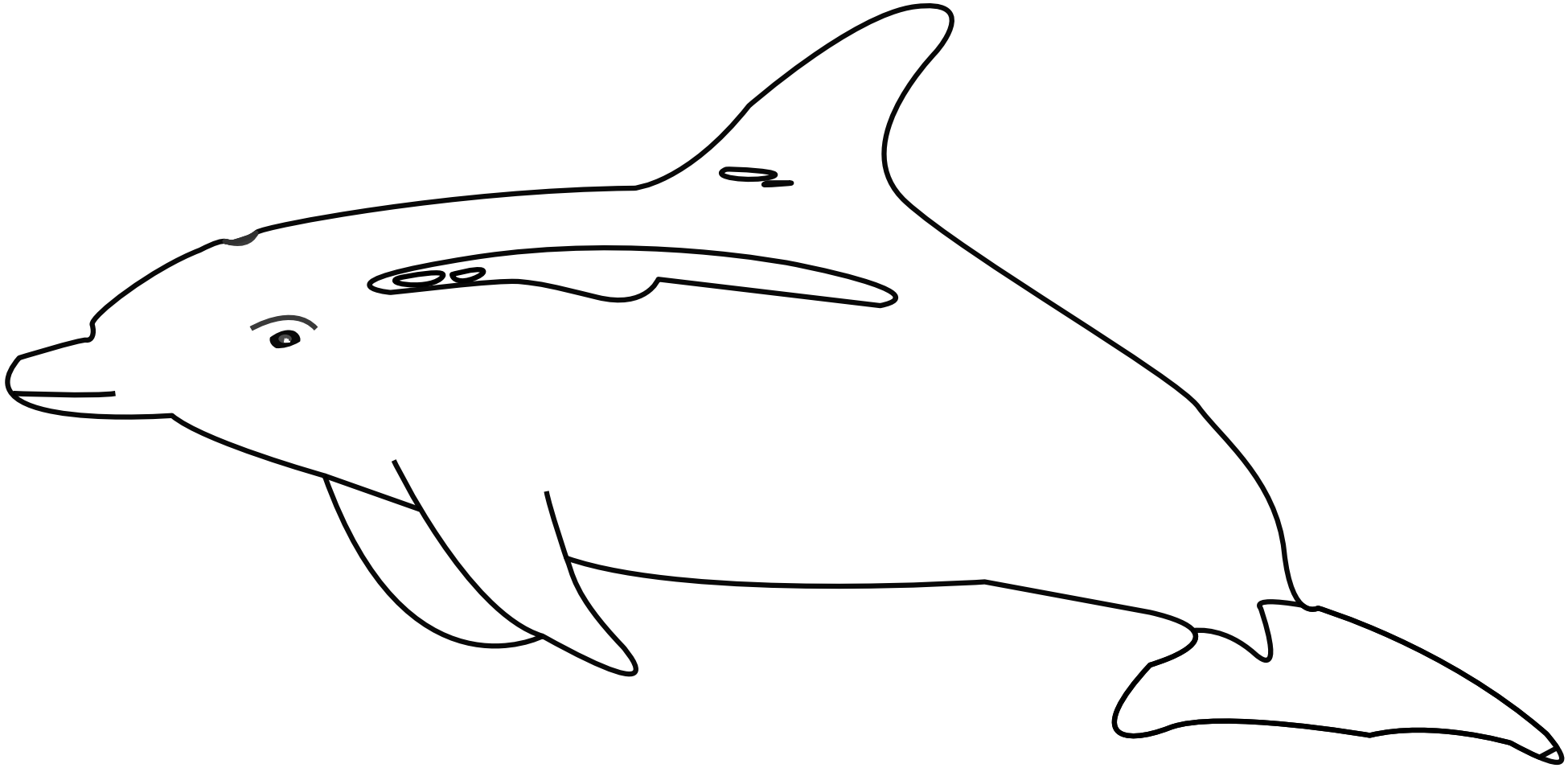

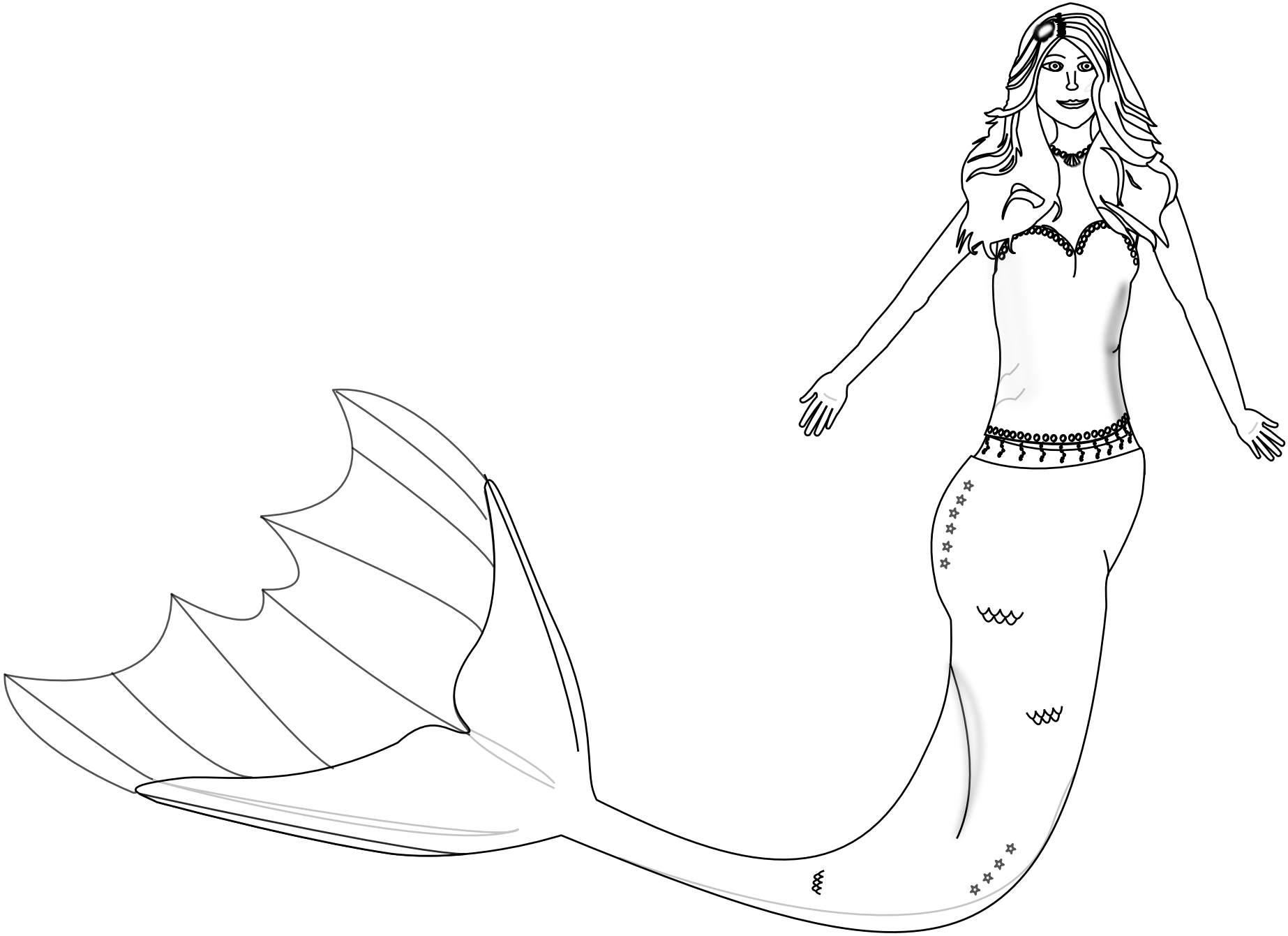

Busy Bunny Learning

Visit BusyBunnies.uk

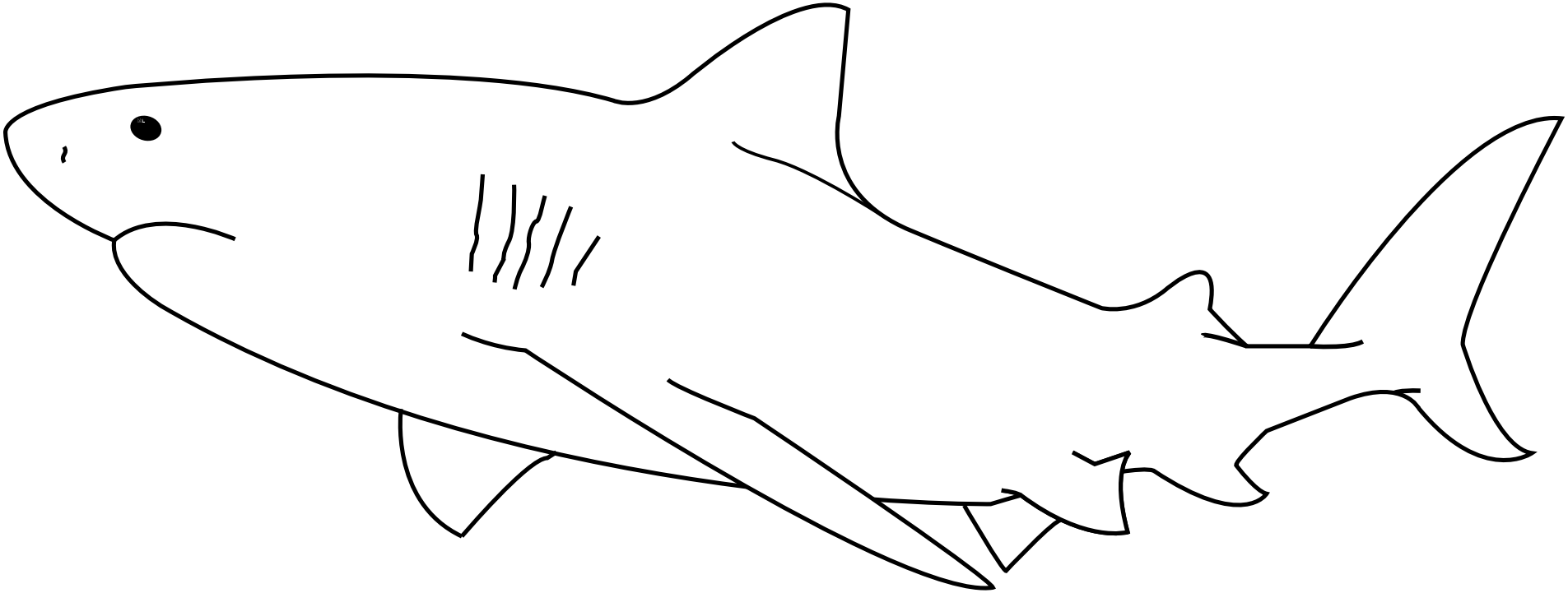